MATHS with Dan

A Medieval Adventure Worksheet (A)

WARM UP - Find your Colour

RED	AMBER	GREEN
1) 5 + 4	1) 18 + 21	1) 138 + 254
2) 8 + 7	2) 46 + 38	2) 3.47 + 21.9
3) 9 – 6	3) 69 - 25	3) 234 - 168
4) 23 – 8	4) 56 - 37	4) 28.4 - 9.21
5) 2 x 8	5) 8 x 6	5) 32 x 6
6) 5 x 6	6) 23 x 5	6) 24 x 68
7) Half of 24	7) ¼ of 32	7) $\frac{2}{3}$ of 54
8) 18 ÷ 3	8) 28 ÷ 10	8) 3.9 ÷ 100

Kubit's Test

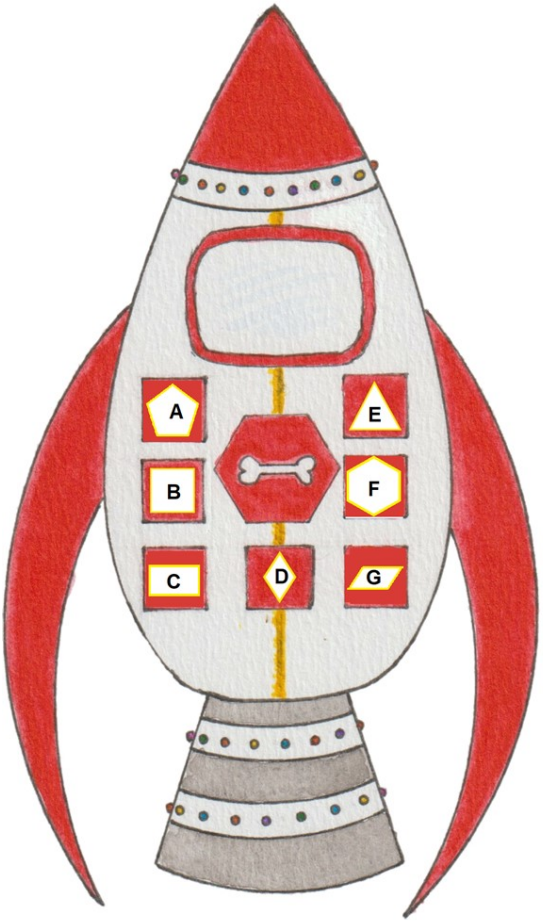

What is the name of the missing shape?

5 + 6 + 16	12 - 8
12 x 4	93 - 48
889 ÷ 7	14^2

BINGO!

Place different integers between 1 and 20 in your grid and pick your power animal:

EAGLE UNICORN DRAGON

MATHS with Dan

A Medieval Adventure Worksheet (B)

Reaching the Caztle

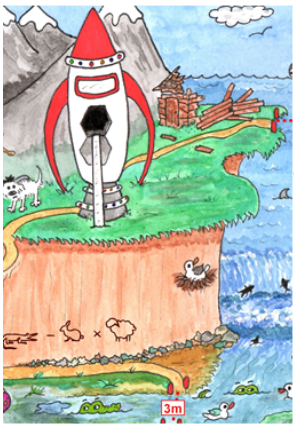

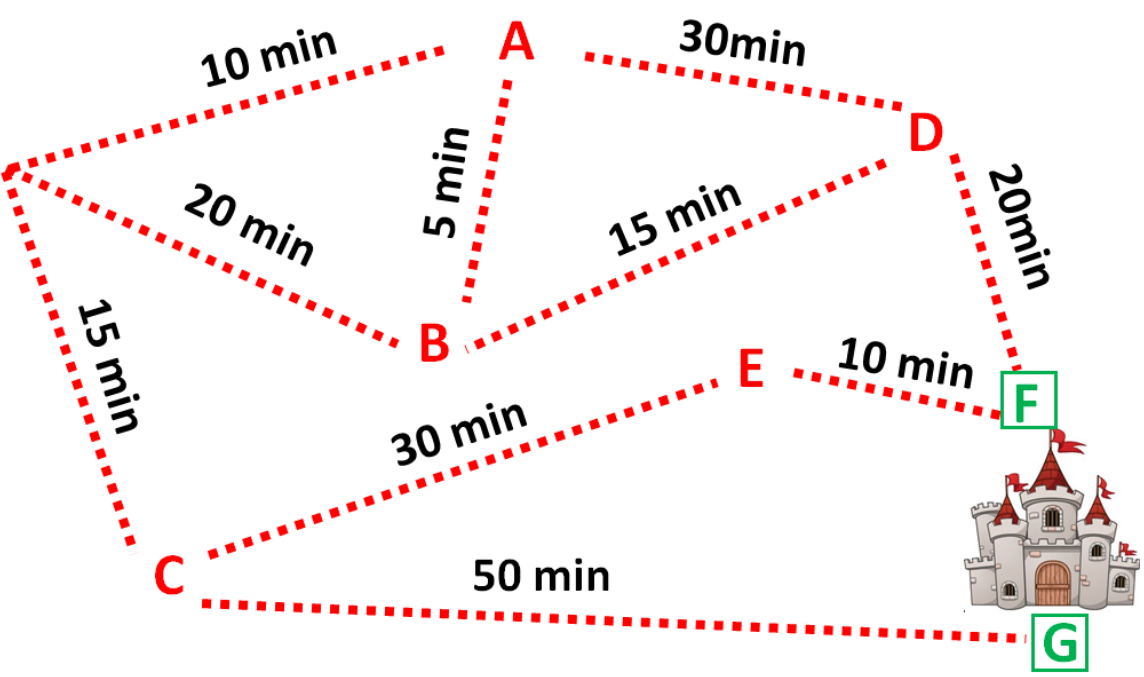

Lowering the Drawbridge

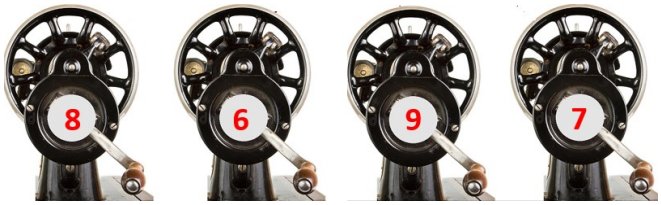

REEL ORDER:

1st	2nd	3rd	4th

Facing the Dragon

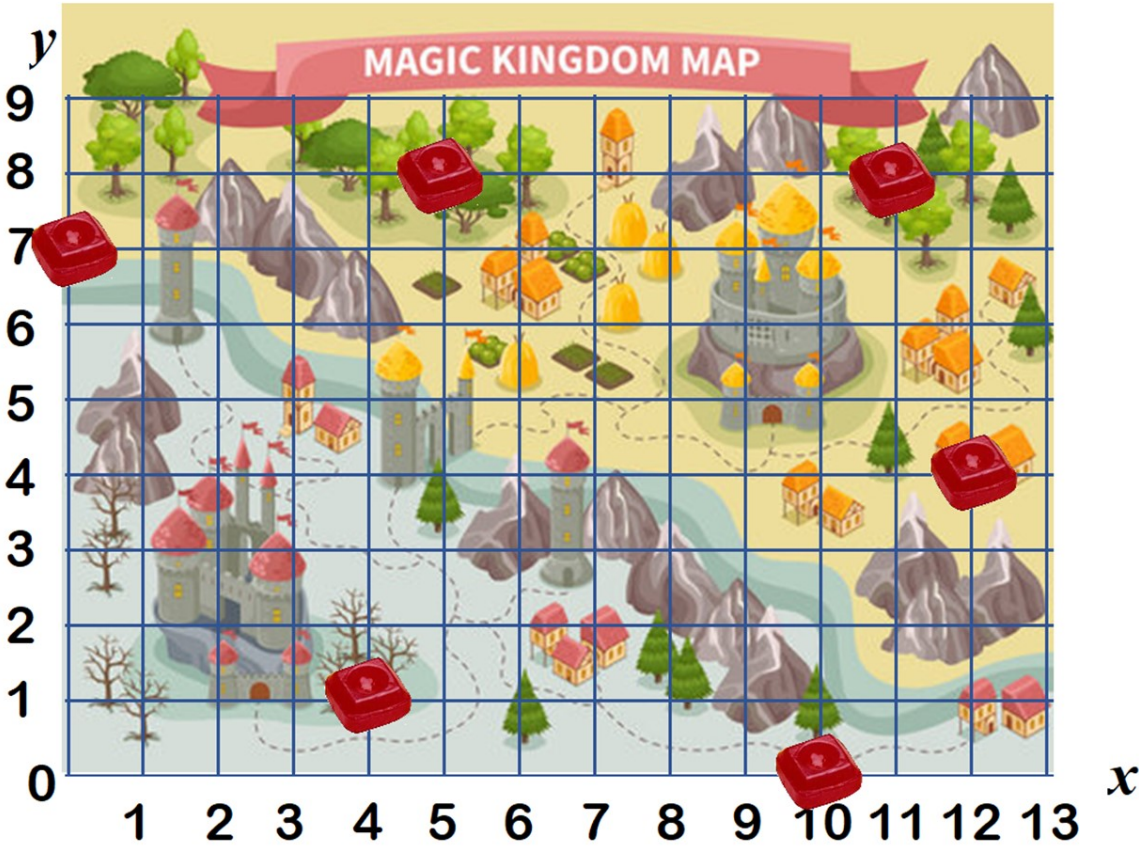

Ruby Locations:

(,)

(,)

(,)

(,)

(,)

(,)

Dragon Lair Location